Name:_____ Date:_____

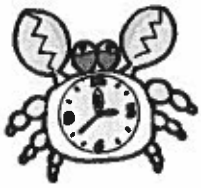

How Much Time?

Half Hour

Worksheet 1

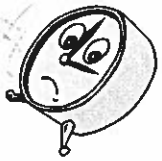

Write the time inside each clock below. Tell how much time has passed.

1)

Fred started cooking at...

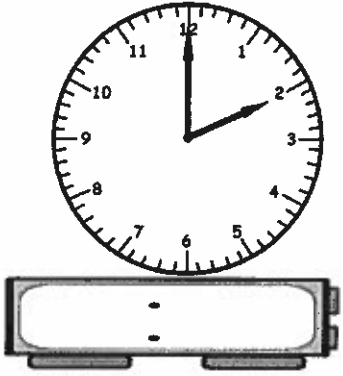

Fred ate lunch at...

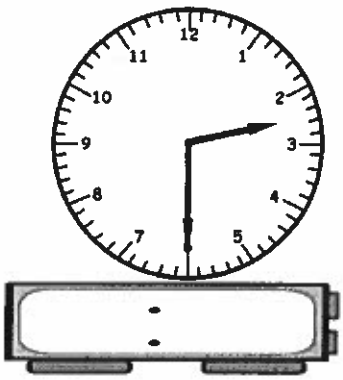

How much time has passed?

_____

2)

Alex went to the store at...

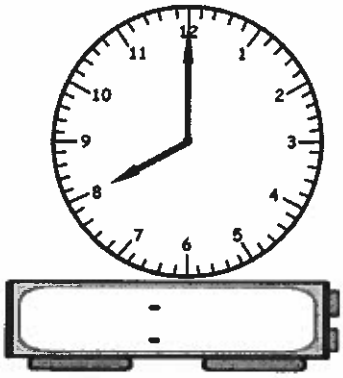

Alex got home at...

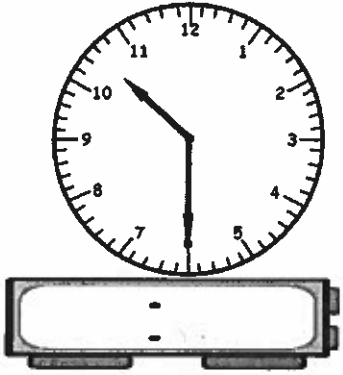

How much time has passed?

_____

3)

Joe went to bed at...

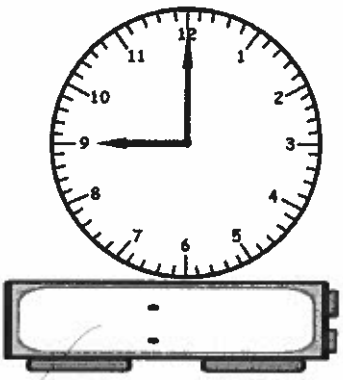

Joe woke up at...

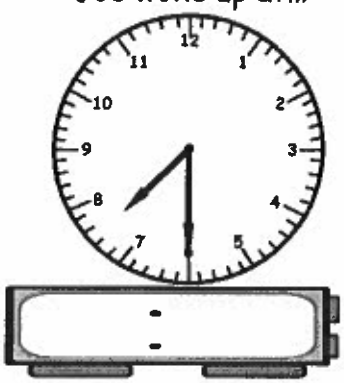

How much time has passed?

_____

©HaveFunTeaching.com

Name:_____ Date:_____

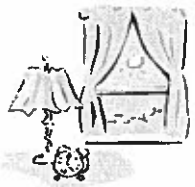

How Much Time?

Hours

Worksheet 1

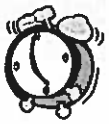

Write the time inside each clock below. Tell how much time has passed.

1)

Josh started cooking at...

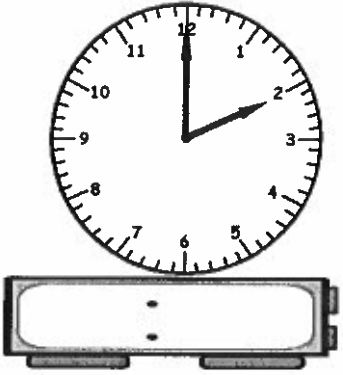

Josh ate lunch at...

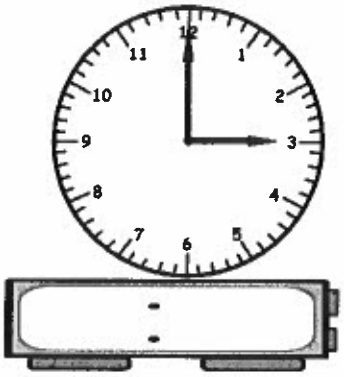

How much time has passed?

_____

---

2)

Bob went to the store at...

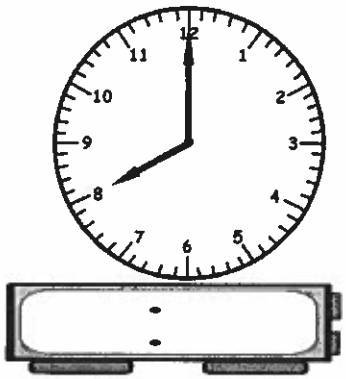

Bob got home at...

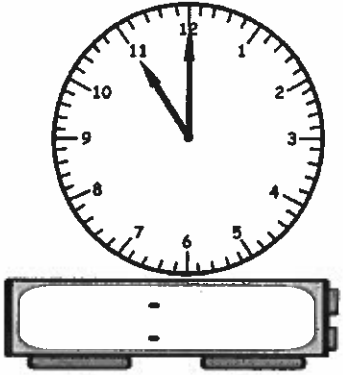

How much time has passed?

_____

---

3)

Ken went to bed at...

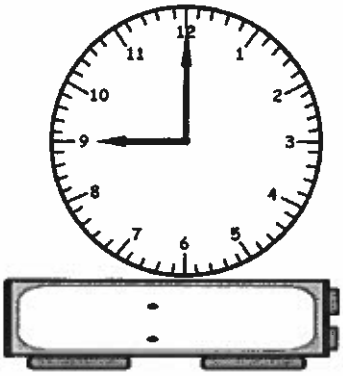

Ken woke up at...

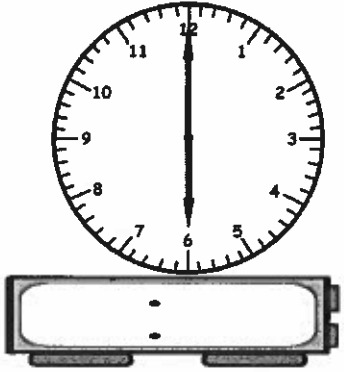

How much time has passed?

_____

©HaveFunTeaching.com

Name:_____ Date:_____

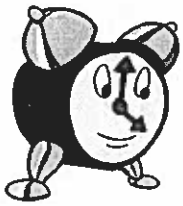

Telling Time

Quarter Hour

Worksheet 1

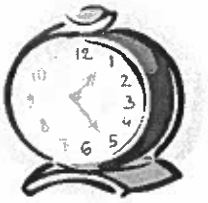

Write the time inside each clock below.

1)

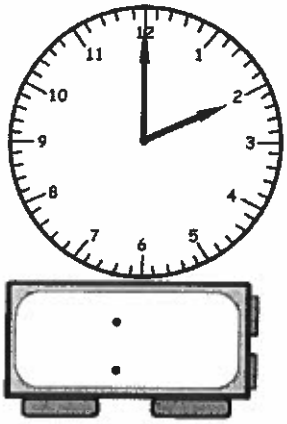

2)

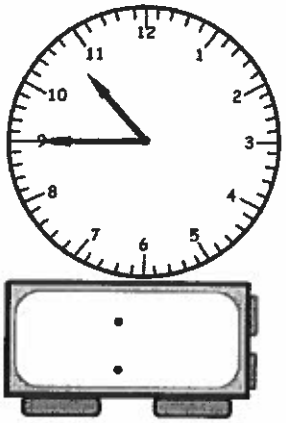

3)

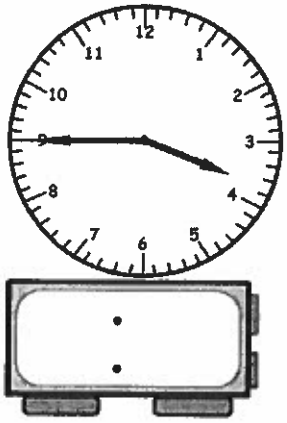

4)

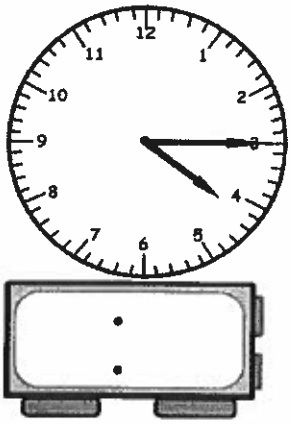

5)

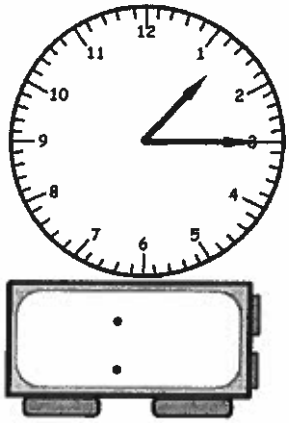

6)

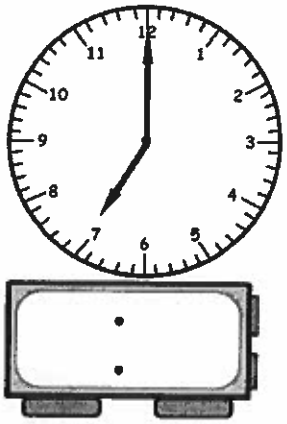

7)

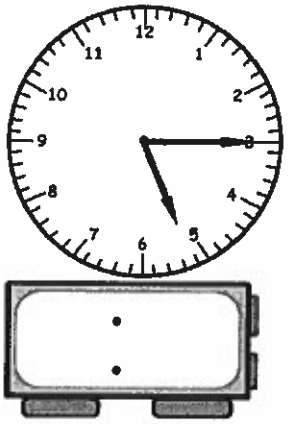

8)

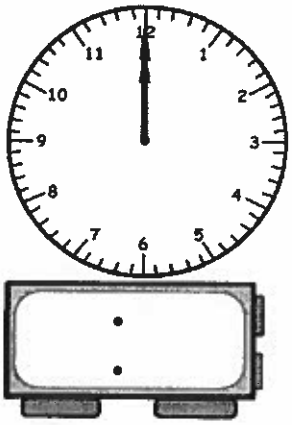

9)

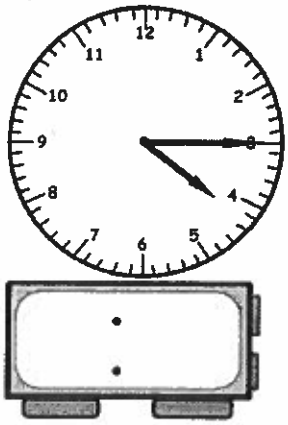

10)

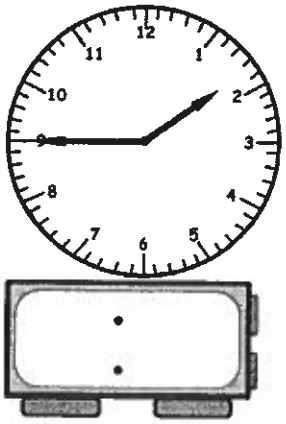

11)

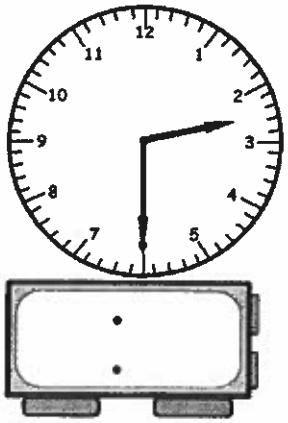

12)

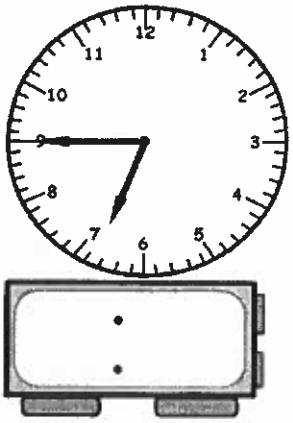

©HaveFunTeaching.com

Name:_____ Date:_____

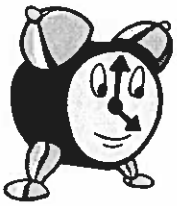

Telling Time

Half Hour

Worksheet 1

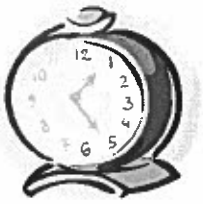

Write the time inside each clock below.

1)

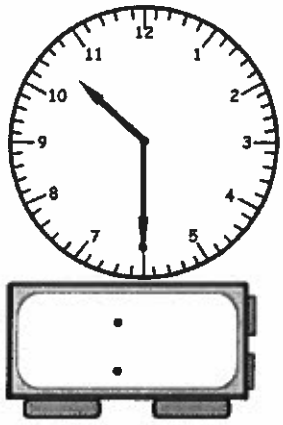

2)

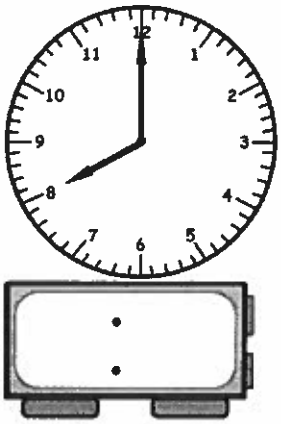

3)

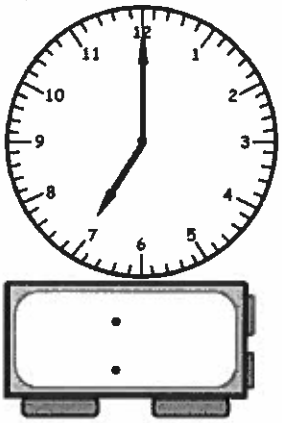

4)

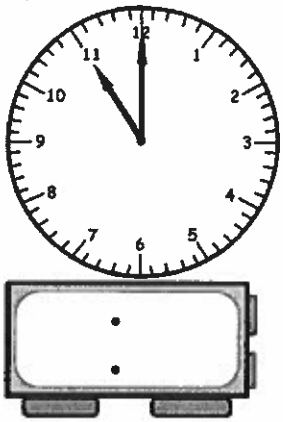

5)

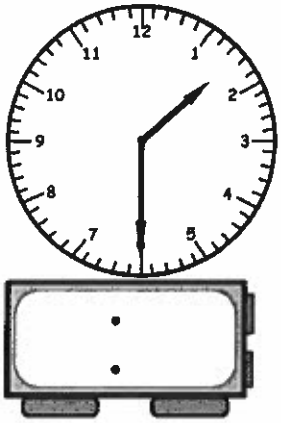

6)

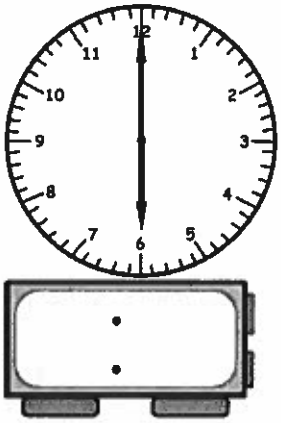

7)

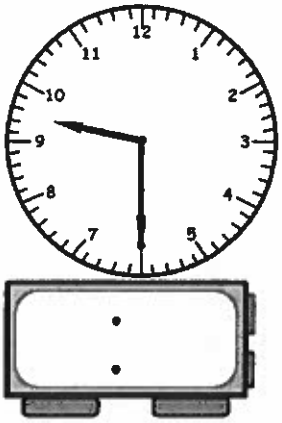

8)

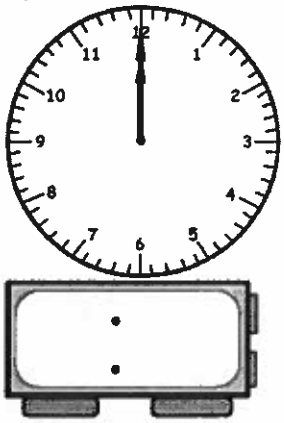

9)

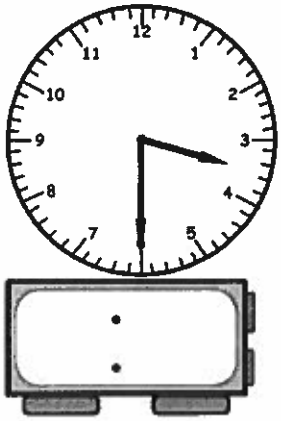

10)

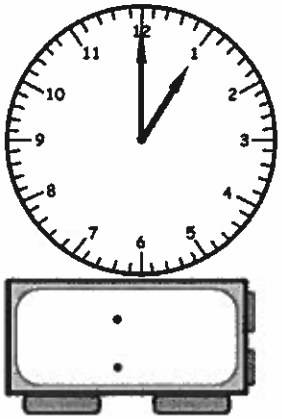

11)

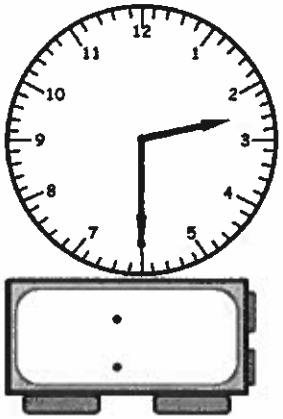

12)

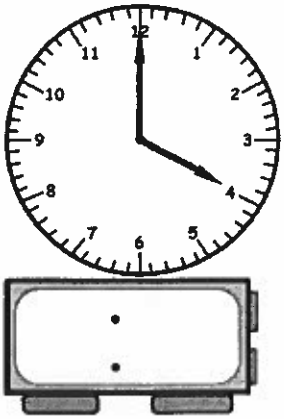

©HaveFunTeaching.com

Name:_____ Date:_____

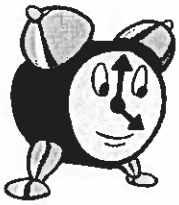

Telling Time

Hour

Worksheet 1

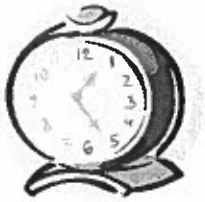

Write the time inside each clock below.

1)

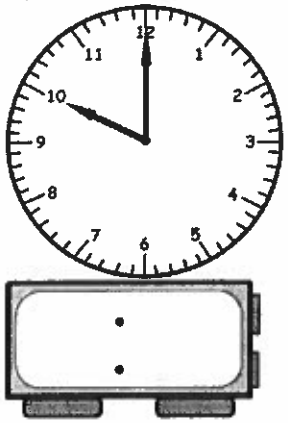

2)

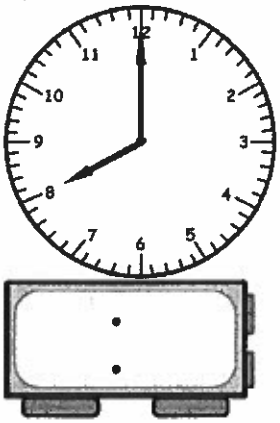

3)

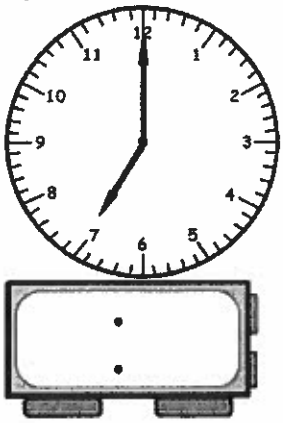

4)

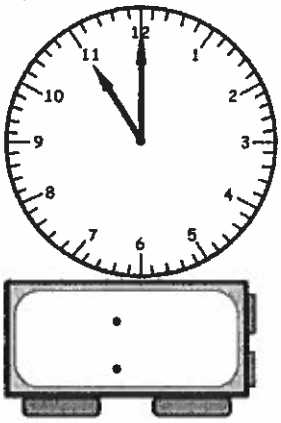

5)

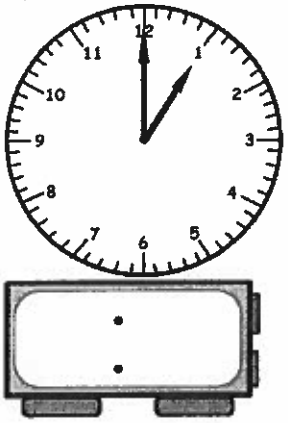

6)

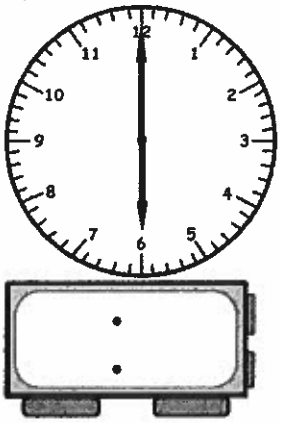

7)

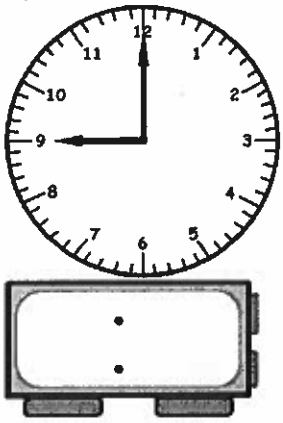

8)

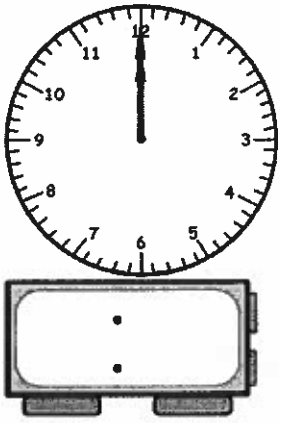

9)

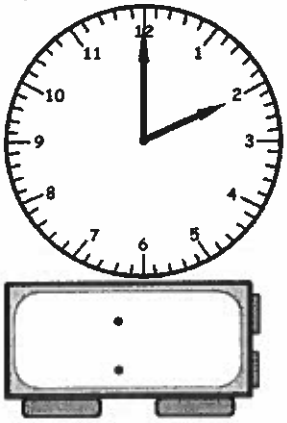

10)

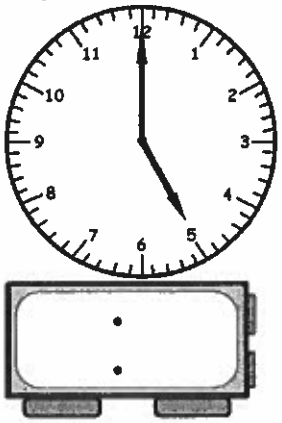

11)

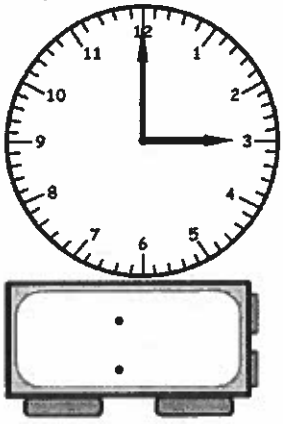

12)

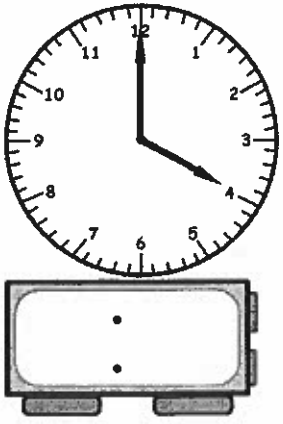

©HaveFunTeaching.com